Number Bonds of 10

Activity Booklet

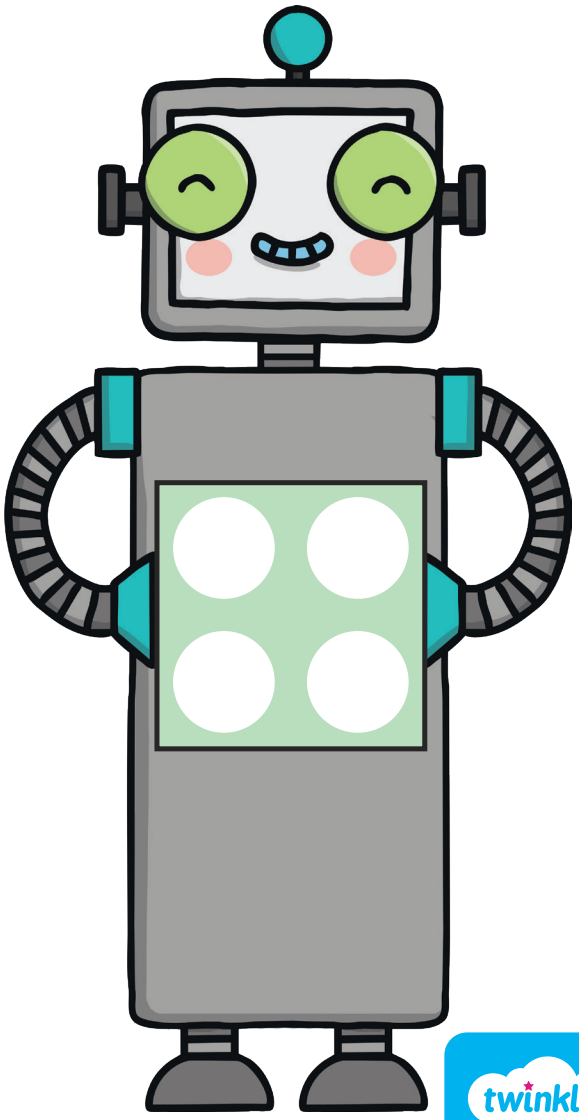

twinkl

Rainbow of 10

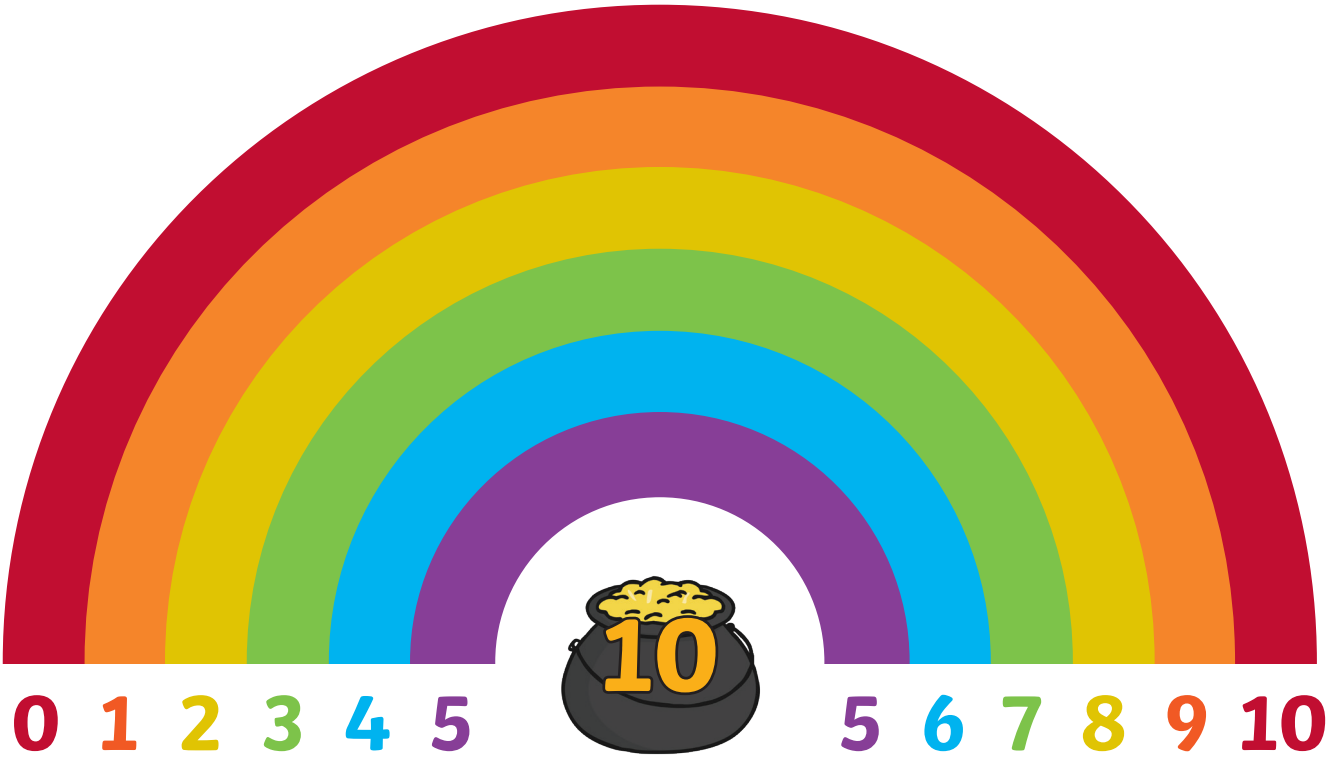

___ + ___ = 10	___ + ___ = 10
___ + ___ = 10	___ + ___ = 10
___ + ___ = 10	___ + ___ = 10
___ + ___ = 10	___ + ___ = 10
___ + ___ = 10	___ + ___ = 10
___ + ___ = 10	___ + ___ = 10

visit twinkl.com
visit oxfordprimary.co.uk/numicon-apparatus
Numicon is a registered trade mark © Oxford University Press.

Numicon Shapes Pieces

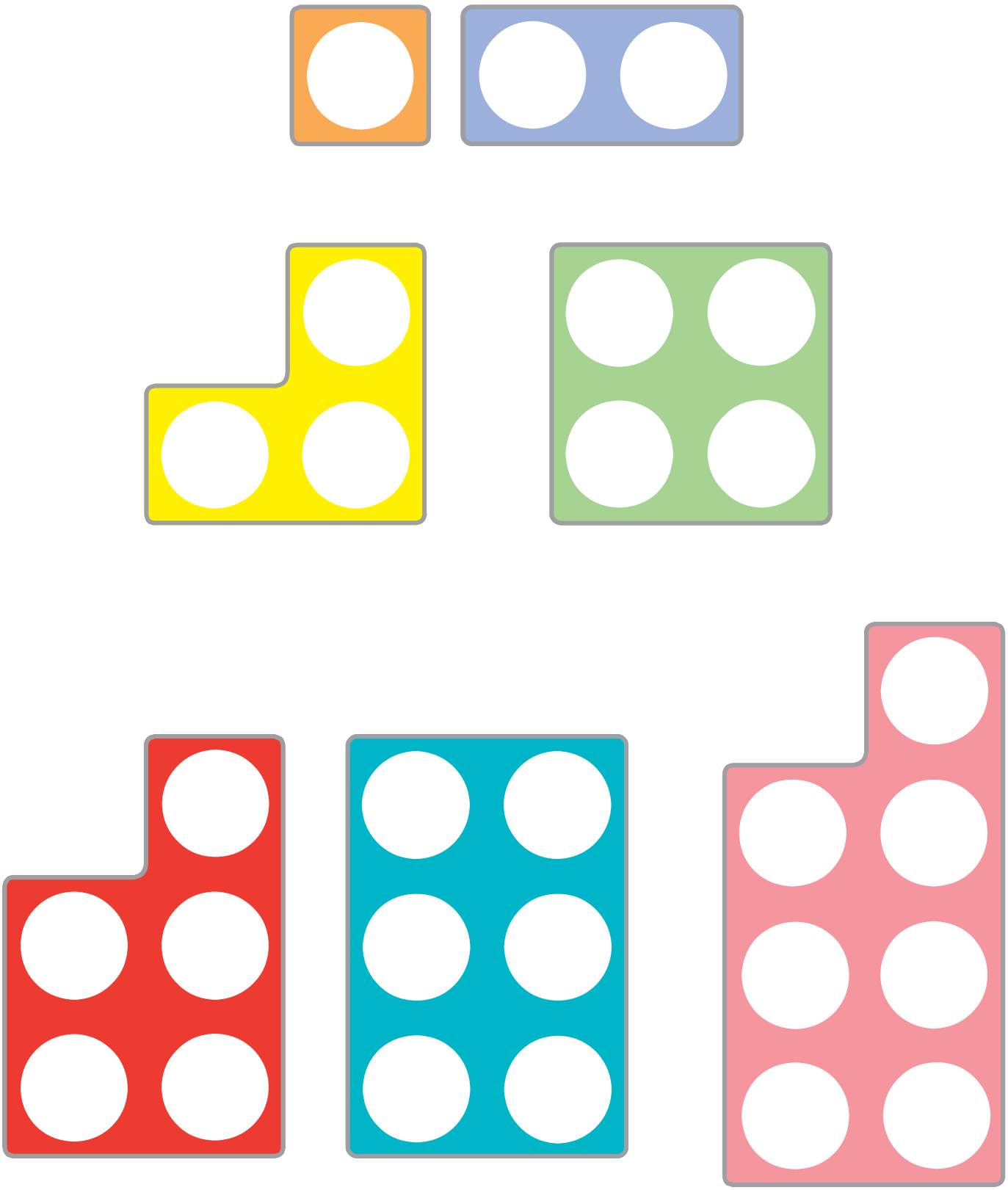

visit twinkl.com
visit oxfordprimary.co.uk/numicon-apparatus
Numicon is a registered trade mark © Oxford University Press.

Numicon Shapes Pieces

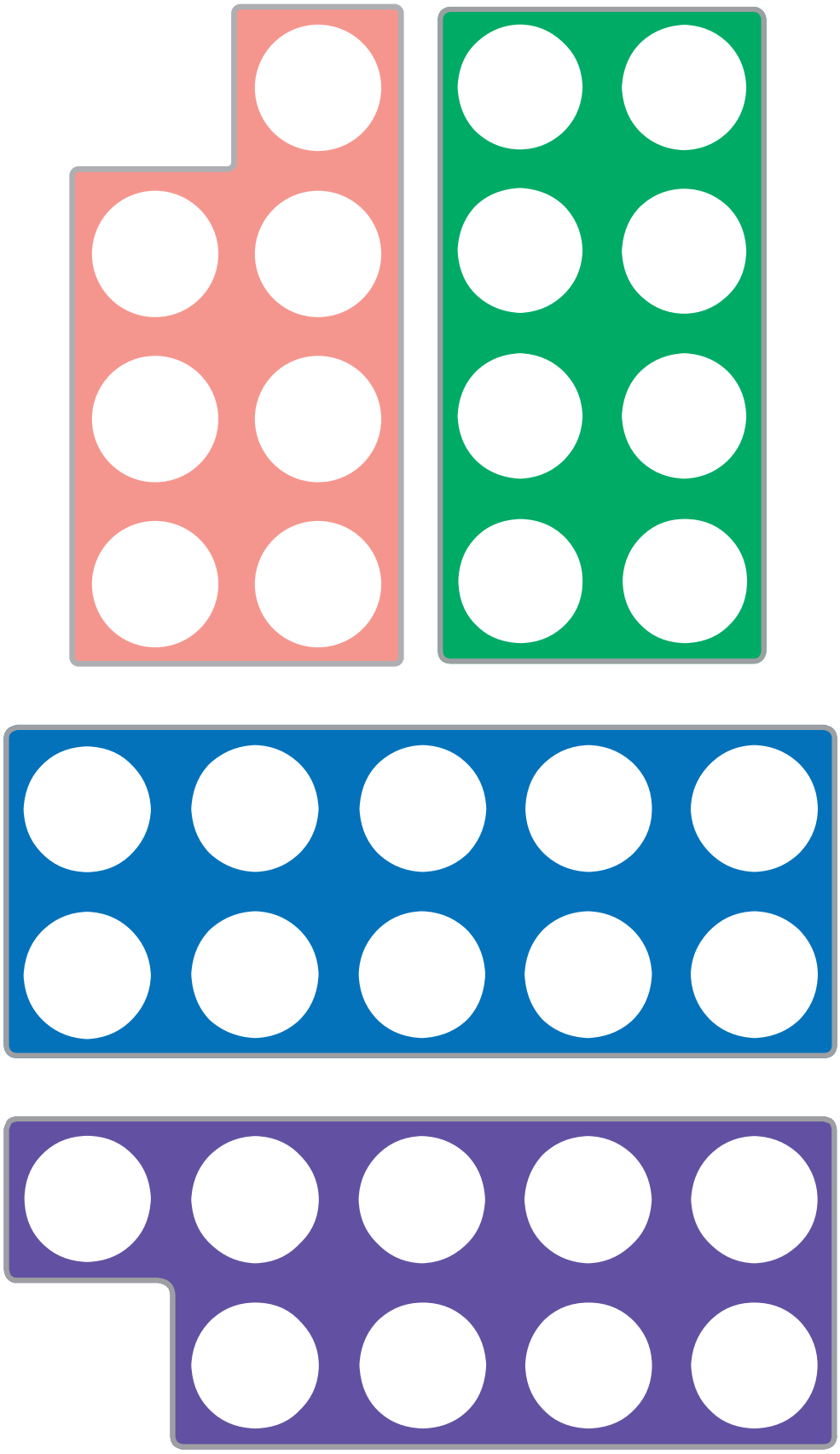

visit twinkl.com
visit oxfordprimary.co.uk/numicon-apparatus
Numicon is a registered trade mark © Oxford University Press.

Say It Make It Write It Mat

Cut these words out and stick them into the 'Read it' section.

1 + 9	2 + 8	7 + 3
6 + 4	5 + 5	10 + 0
9 + 1	8 + 2	3 + 7
4 + 6	0 + 10	

visit twinkl.com
visit oxfordprimary.co.uk/numicon-apparatus
Numicon is a registered trade mark © Oxford University Press.

Read it

Write it

Make it

visit twinkl.com

visit oxfordprimary.co.uk/numicon-apparatus

Numicon is a registered trade mark © Oxford University Press.

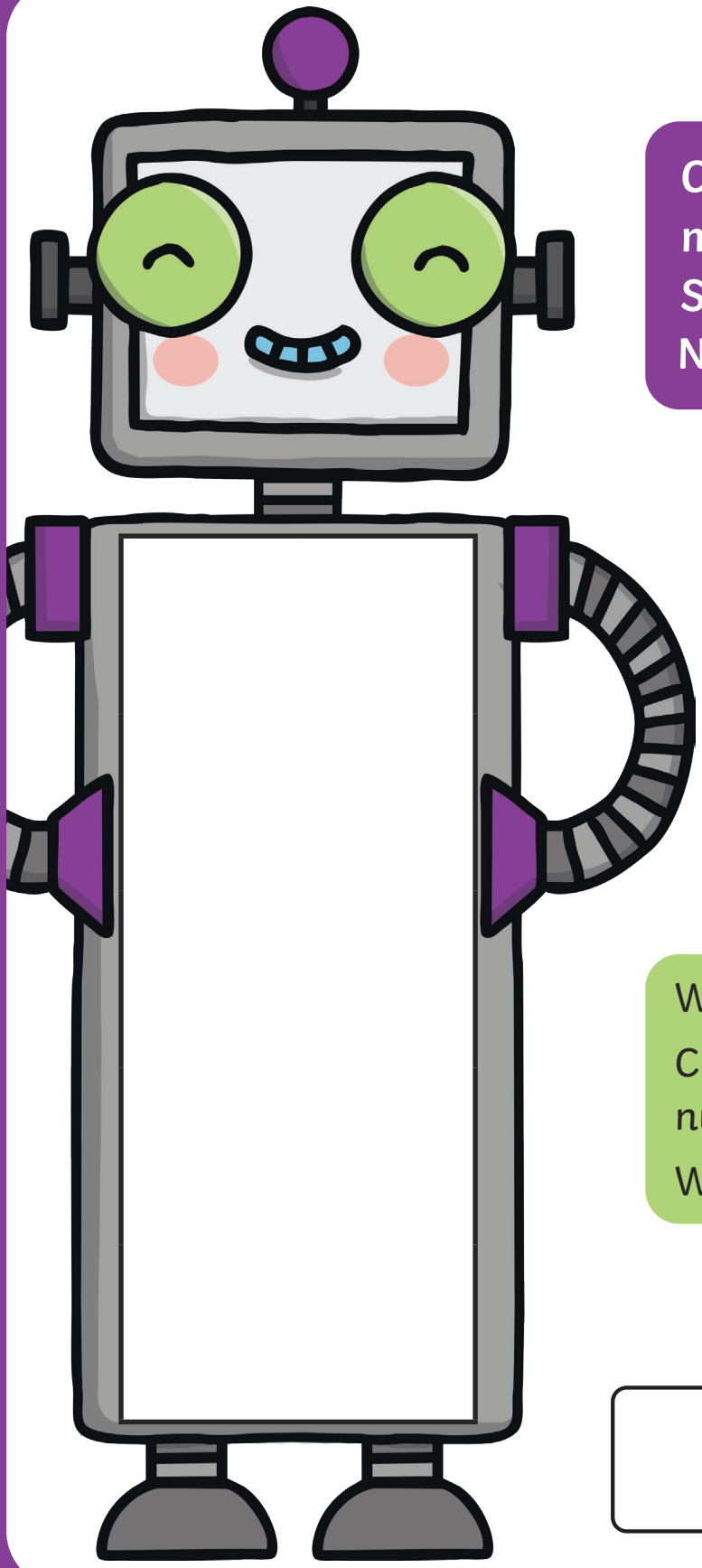

Can you find the matching Numicon Shapes to fill this Numicon Shapes robot?

Which pieces did you use?

Can you write a number sentence?

What is the total?

☐ + ☐ = ☐

visit twinkl.com

visit oxfordprimary.co.uk/numicon-apparatus

Numicon is a registered trade mark © Oxford University Press.

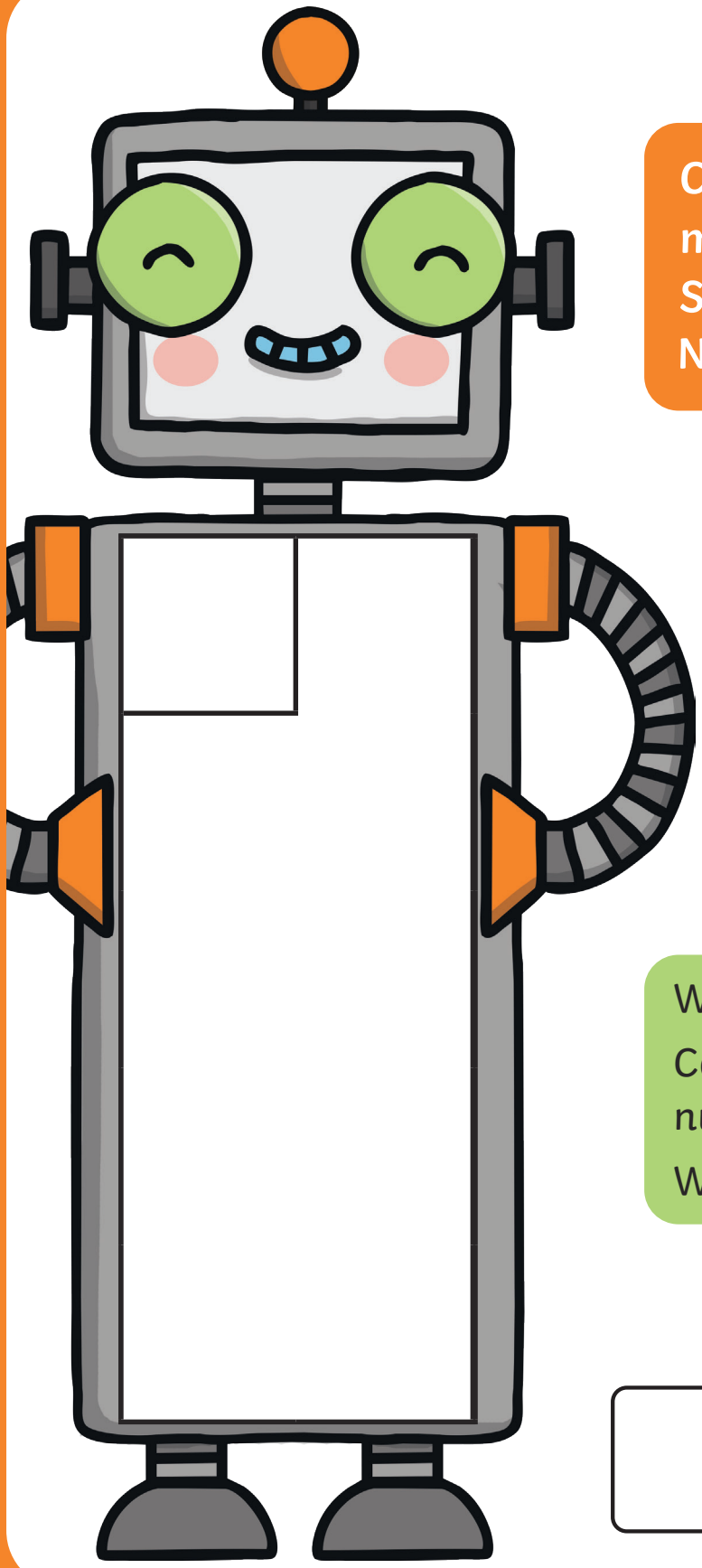

Can you find the matching Numicon Shapes to fill this Numicon Shapes robot?

Which pieces did you use?

Can you write a number sentence?

What is the total?

☐ + ☐ = ☐

visit twinkl.com

visit oxfordprimary.co.uk/numicon-apparatus

Numicon is a registered trade mark © Oxford University Press.

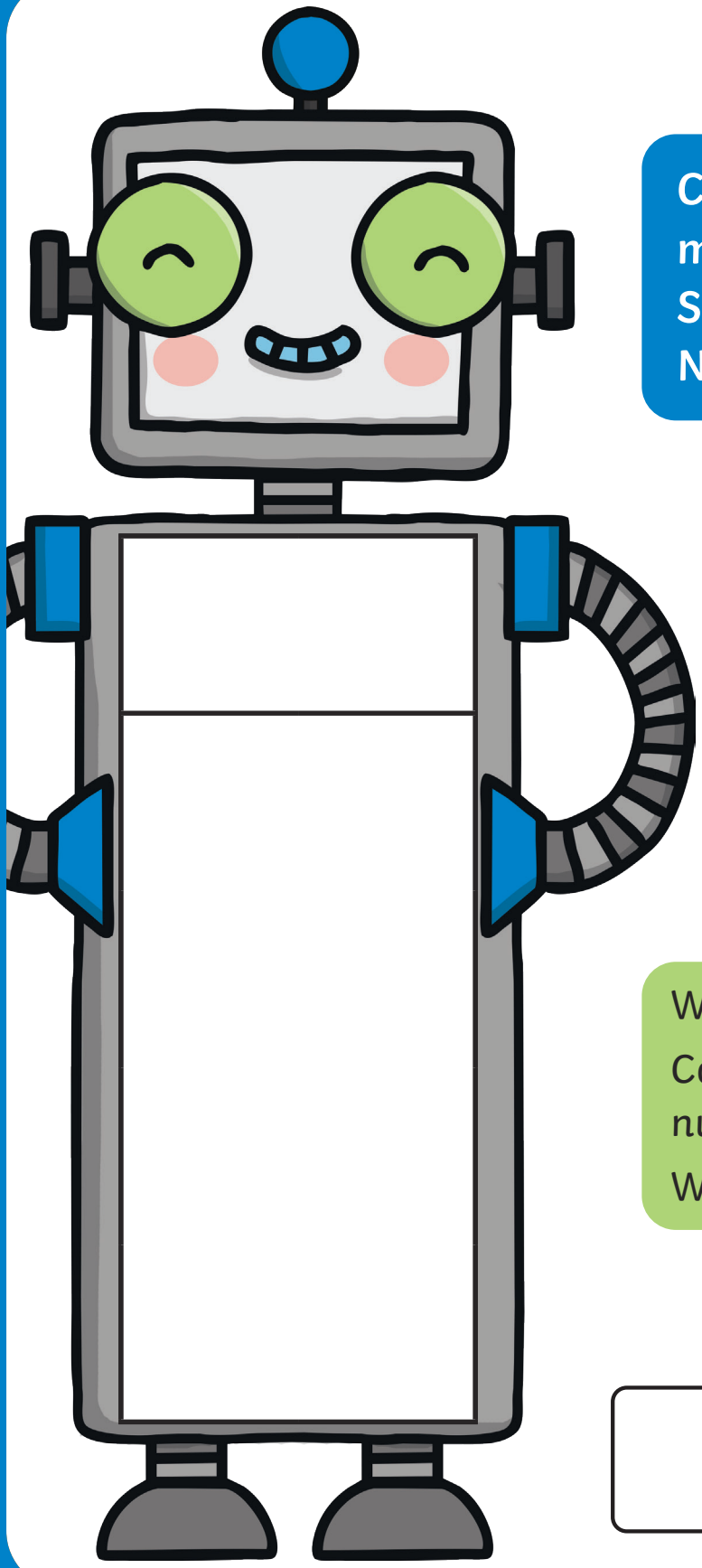

Can you find the matching Numicon Shapes to fill this Numicon Shapes robot?

Which pieces did you use?

Can you write a number sentence?

What is the total?

☐ + ☐ = ☐

visit twinkl.com

visit oxfordprimary.co.uk/numicon-apparatus

Numicon is a registered trade mark © Oxford University Press.

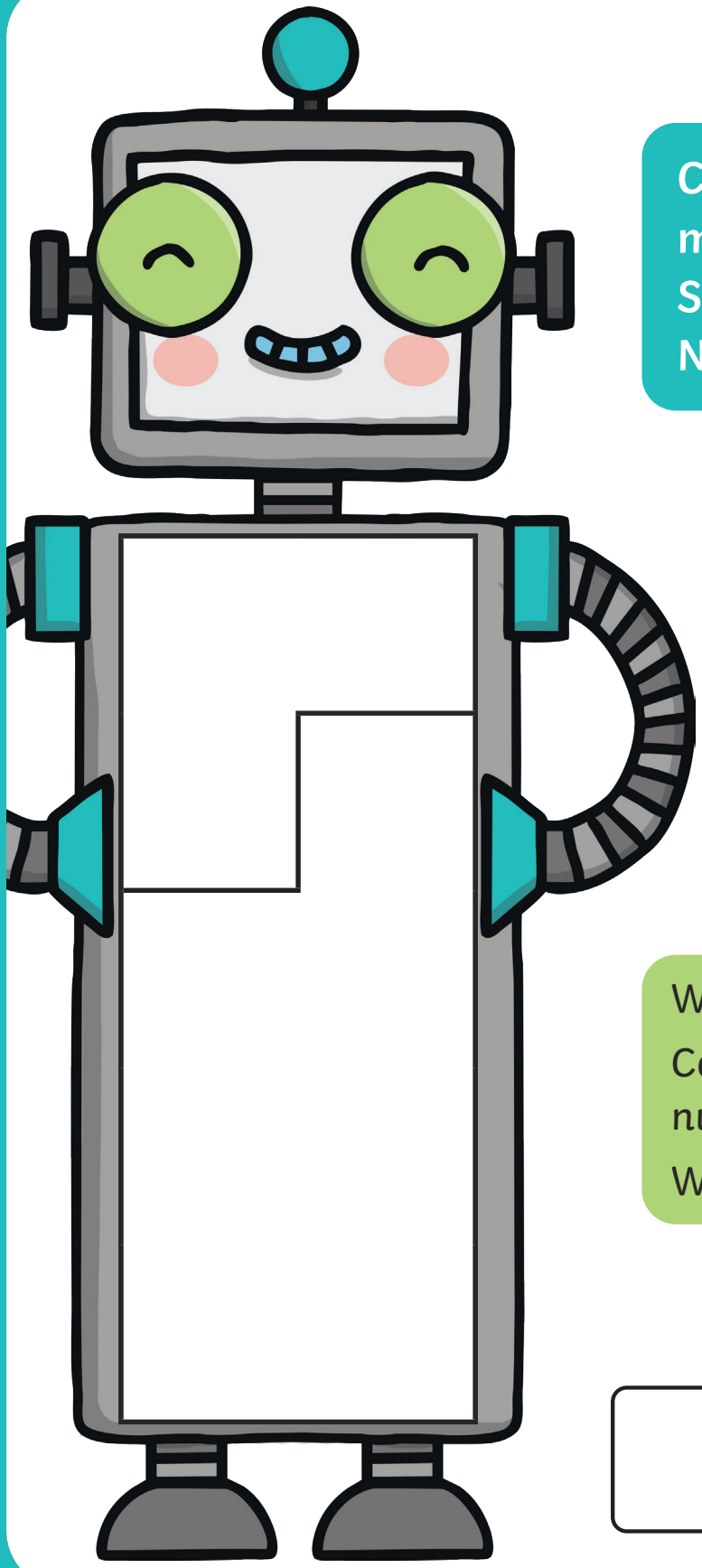

Can you find the matching Numicon Shapes to fill this Numicon Shapes robot?

Which pieces did you use?

Can you write a number sentence?

What is the total?

☐ + ☐ = ☐

visit twinkl.com

visit oxfordprimary.co.uk/numicon-apparatus

Numicon is a registered trade mark © Oxford University Press.

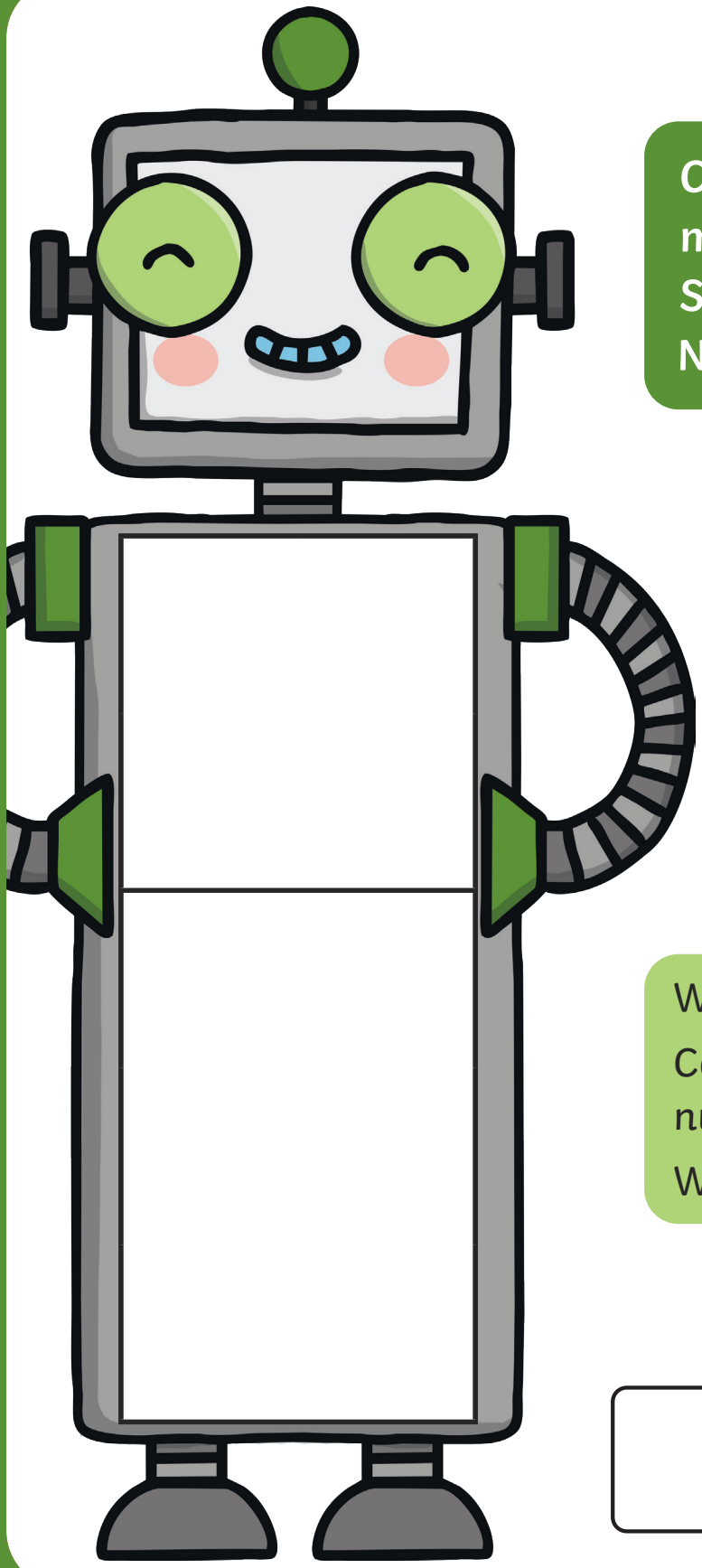

Can you find the matching Numicon Shapes to fill this Numicon Shapes robot?

Which pieces did you use?

Can you write a number sentence?

What is the total?

☐ + ☐ = ☐

visit twinkl.com

visit oxfordprimary.co.uk/numicon-apparatus

Numicon is a registered trade mark © Oxford University Press.

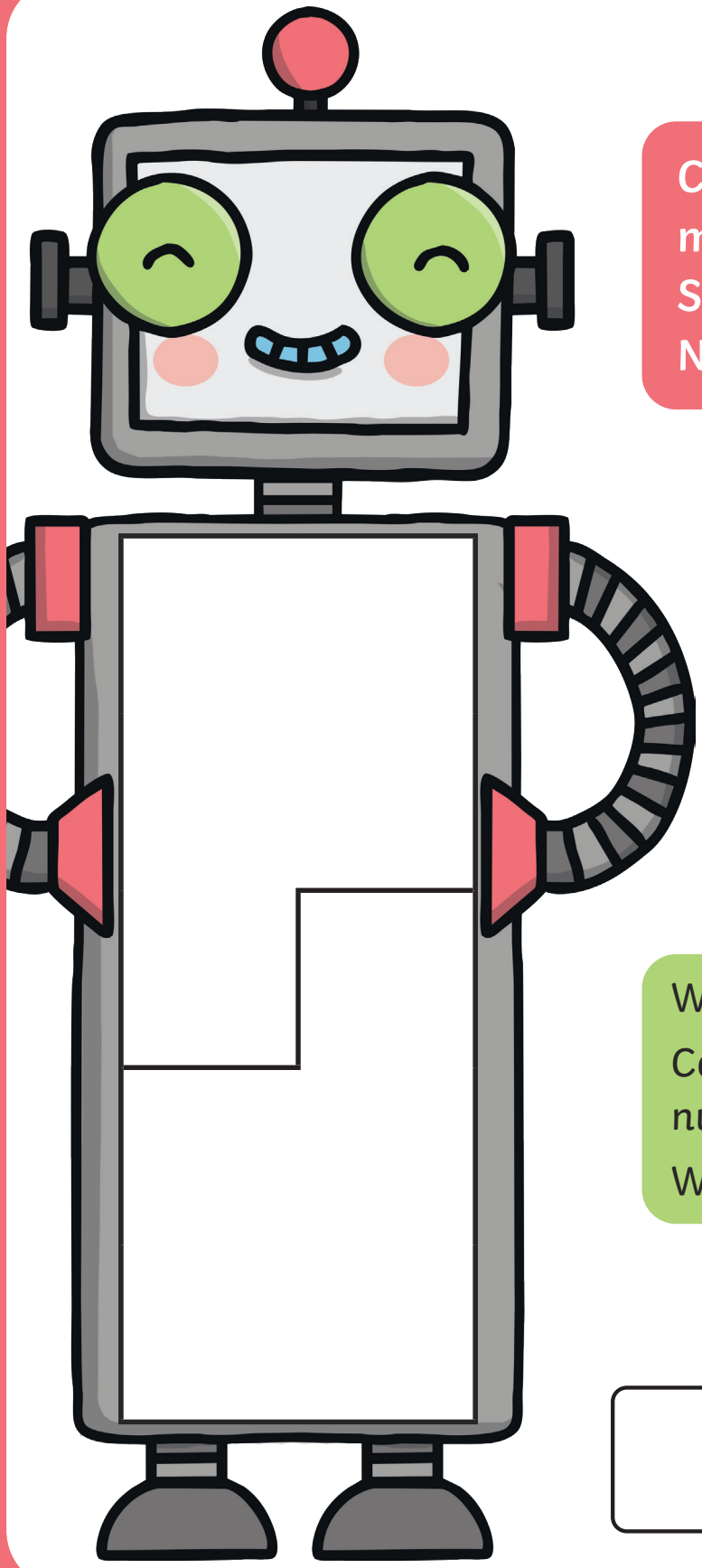

Can you find the matching Numicon Shapes to fill this Numicon Shapes robot?

Which pieces did you use?

Can you write a number sentence?

What is the total?

☐ + ☐ = ☐

visit twinkl.com

visit oxfordprimary.co.uk/numicon-apparatus

Numicon is a registered trade mark © Oxford University Press.

Number Bonds of Ten Using Numicon Shapes

How many ways can you make 10? Write your addition statement underneath each representation.

E.g.

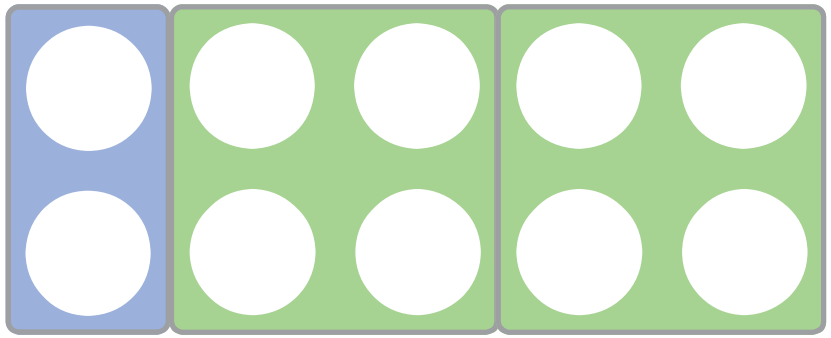

2 + 4 + 4 = 10

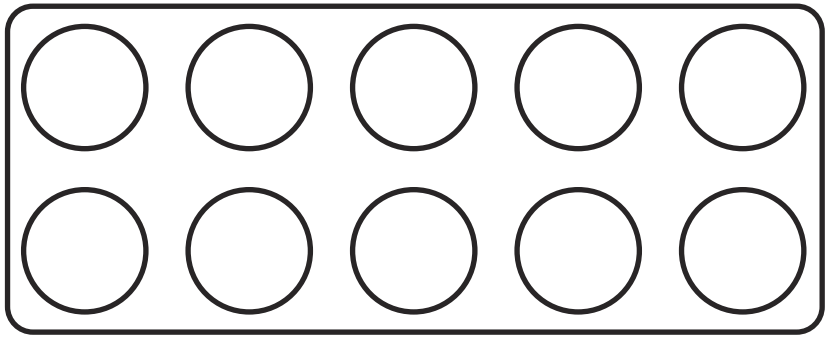

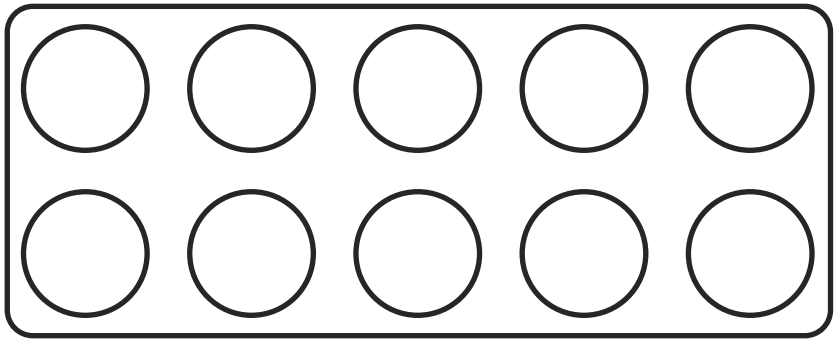

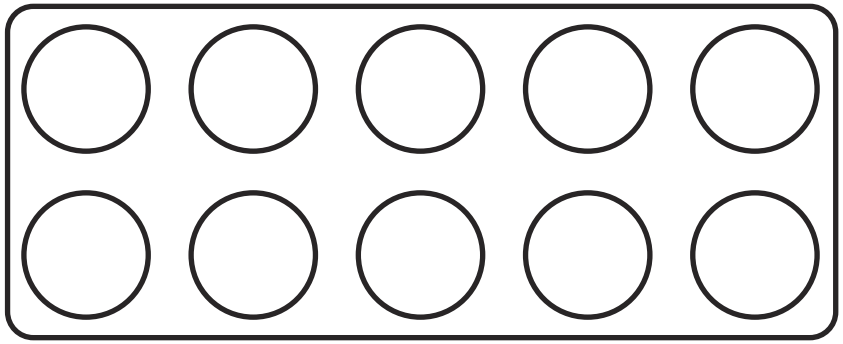

visit twinkl.com

visit oxfordprimary.co.uk/numicon-apparatus

Numicon is a registered trade mark © Oxford University Press.

Number Bonds of Ten Using Numicon Shapes

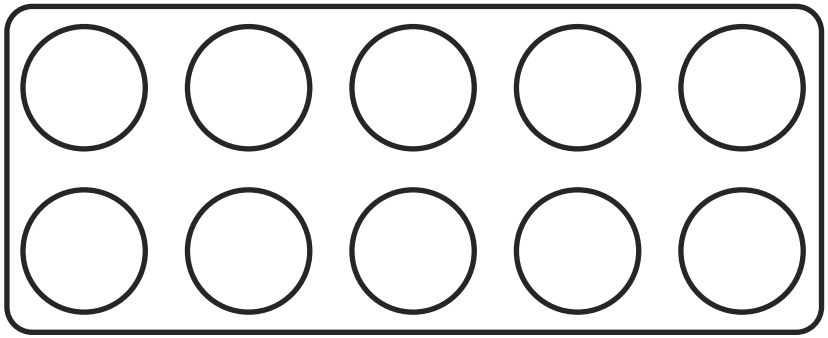

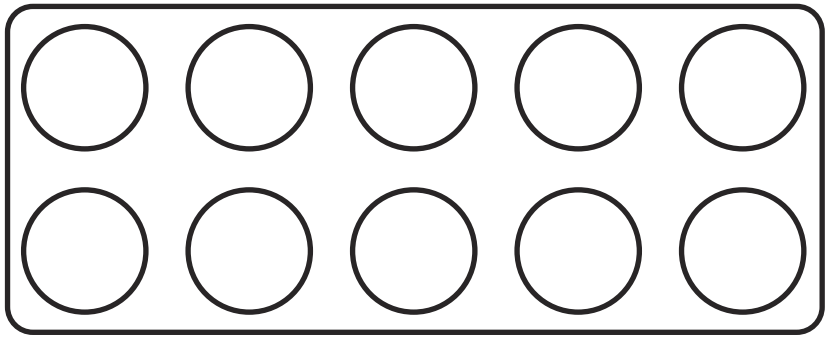

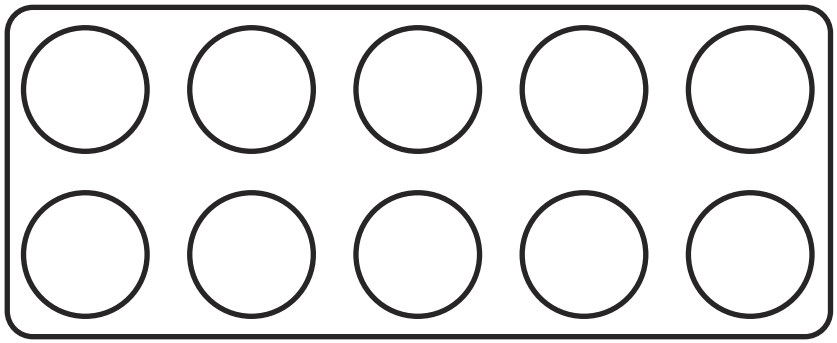

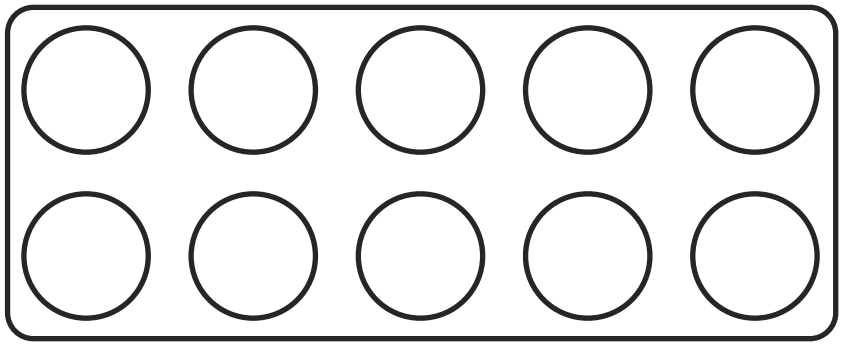

How many ways can you make 10? Write your addition statement underneath each representation.

visit twinkl.com

visit oxfordprimary.co.uk/numicon-apparatus

Numicon is a registered trade mark © Oxford University Press.

Make Ten Number Rods Game

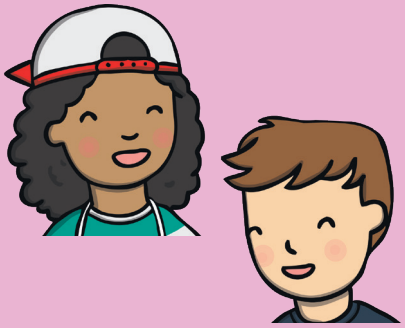

You will need:

- A partner
- A Number Rods Spinner
- Number rods of different colours

Instructions

- Take turns to spin the spinner and take a rod.

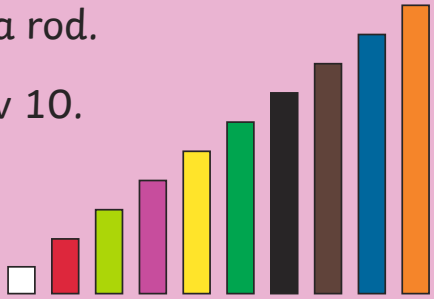

- Use your rods to make models that show 10.
- The winner is the first person to make three models showing ten.

Talk About...

How did you check whether your rods totalled 10?

Did you make any tens using more than two rods?

What is the least number of turns you would need to take to win the game?

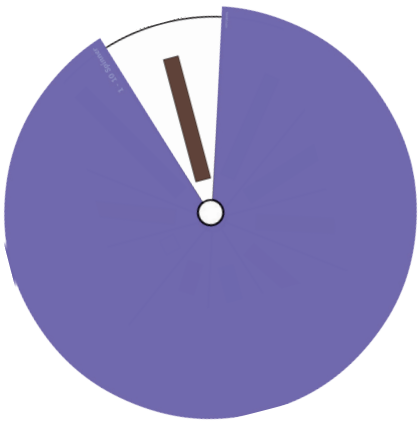

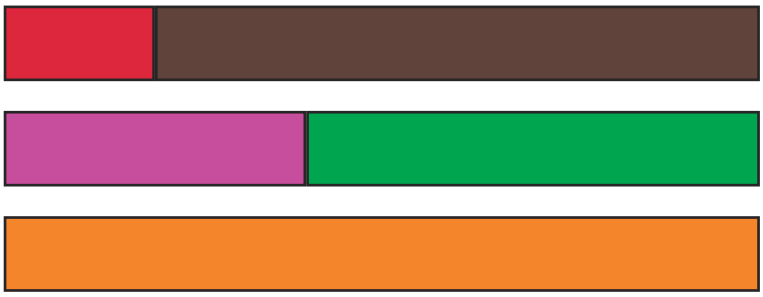

visit twinkl.com
visit oxfordprimary.co.uk/numicon-apparatus
Numicon is a registered trade mark © Oxford University Press.

Make Ten Number Rods Game

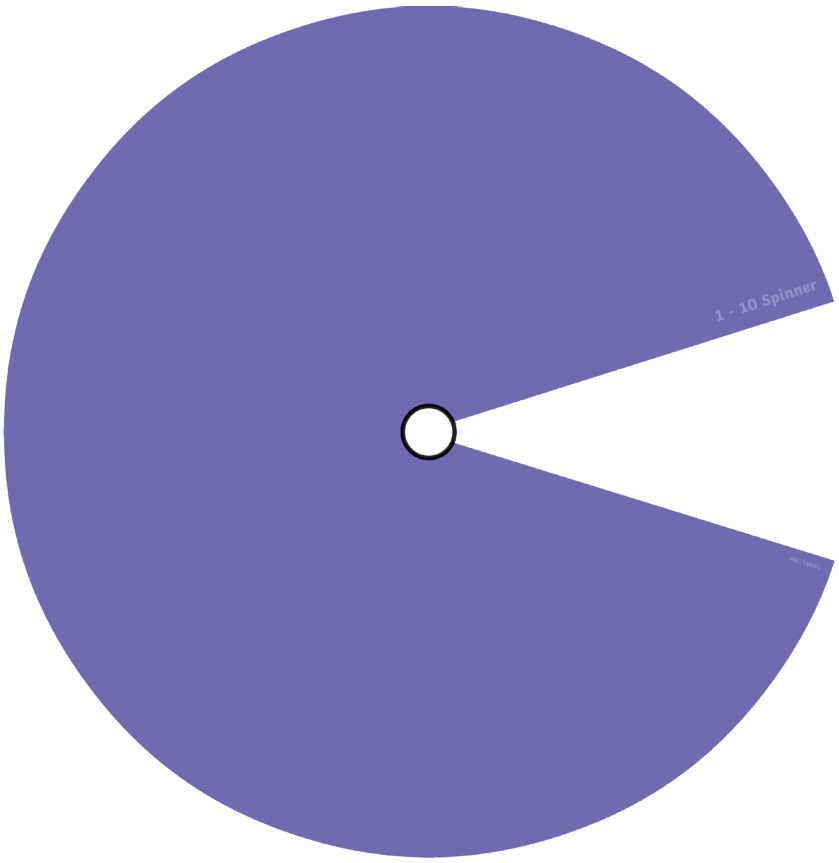

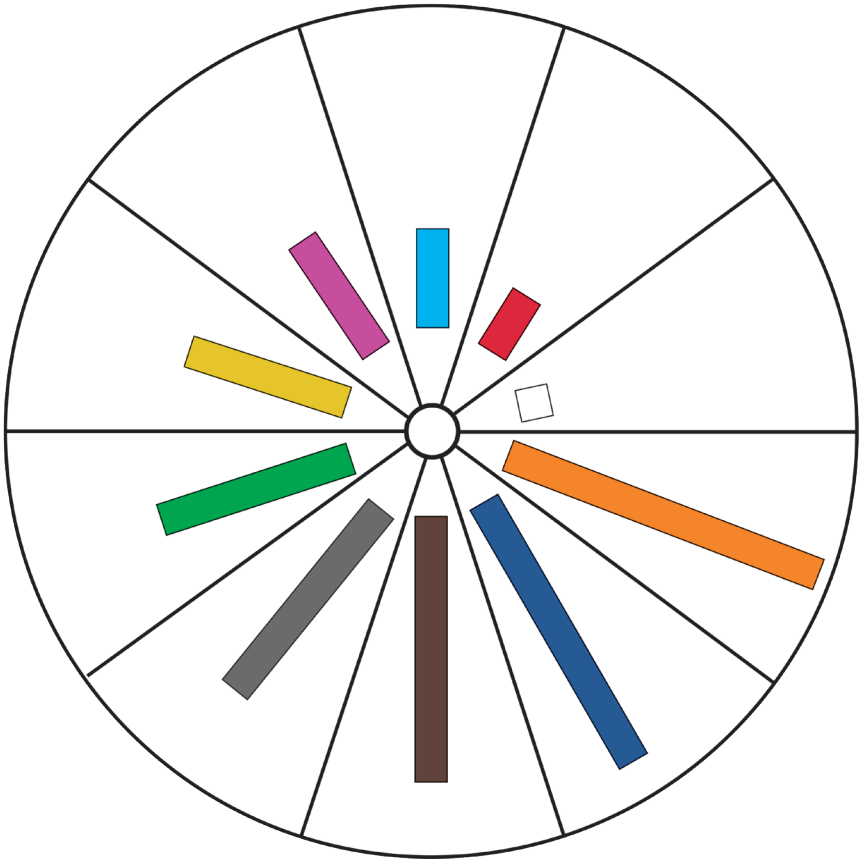

visit twinkl.com
visit oxfordprimary.co.uk/numicon-apparatus
Numicon is a registered trade mark © Oxford University Press.

Number Bonds of 10 Number Line Challenge Cards

7 + ☐ = 10

0 1 2 3 4 5 6 7 8 9 10

Number Bonds of 10 Number Line Challenge Cards

6 + ☐ = 10

0 1 2 3 4 5 6 7 8 9 10

Number Bonds of 10 Number Line Challenge Cards

5 + ☐ = 10

0 1 2 3 4 5 6 7 8 9 10

Number Bonds of 10 Number Line Challenge Cards

4 + ☐ = 10

0 1 2 3 4 5 6 7 8 9 10

visit twinkl.com

visit oxfordprimary.co.uk/numicon-apparatus

Numicon is a registered trade mark © Oxford University Press.

Number Bonds of 10 Number Line Challenge Cards

□ + 10 = 10

0 1 2 3 4 5 6 7 8 9 10

Number Bonds of 10 Number Line Challenge Cards

□ + 9 = 10

0 1 2 3 4 5 6 7 8 9 10

Number Bonds of 10 Number Line Challenge Cards

□ + 8 = 10

0 1 2 3 4 5 6 7 8 9 10

Number Bonds of 10 Number Line Challenge Cards

□ + 7 = 10

0 1 2 3 4 5 6 7 8 9 10

visit twinkl.com

visit oxfordprimary.co.uk/numicon-apparatus

Numicon is a registered trade mark © Oxford University Press.

Number Bonds of 10 Number Line Challenge Cards

☐ + 2 = 10

0 1 2 3 4 5 6 7 8 9 10

Number Bonds of 10 Number Line Challenge Cards

☐ + 1 = 10

0 1 2 3 4 5 6 7 8 9 10

Number Bonds of 10 Number Line Challenge Cards

☐ + 0 = 10

0 1 2 3 4 5 6 7 8 9 10

Number Bonds of 10 Number Line Challenge Cards

0 + 10 = ☐

0 1 2 3 4 5 6 7 8 9 10

visit twinkl.com

visit oxfordprimary.co.uk/numicon-apparatus

Numicon is a registered trade mark © Oxford University Press.

Use known number facts to fill in the missing numbers on these bar models.

1.

10	

2.

10	

3.

10	

4.

10	

5.

10	

6.

10	

7.

10	

8.

10	

9.

10	

10.

10	

visit twinkl.com

visit oxfordprimary.co.uk/numicon-apparatus

Numicon is a registered trade mark © Oxford University Press.

Number Bonds of 10 Wordsearch

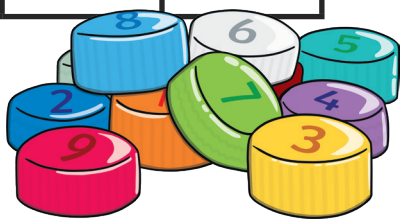

Find all the number bonds of 10 that are hidden within the grid.

- These are hidden vertically, horizontally and diagonally.
- There must be a plus sign between the two numbers for it to count.
- There are 11 calculations to find.

1	+	9	6	+	6	2	4
2	6	+	4	0	5	+	1
+	10	+	8	+	6	3	+
3	3	+	7	10	1	+	5
5	+	8	+	1	7	6	8
+	5	+	4	2	+	10	2
5	+	2	8	+	3	+	+
5	+	9	+	1	4	0	8

visit twinkl.com
visit oxfordprimary.co.uk/numicon-apparatus
Numicon is a registered trade mark © Oxford University Press.

Numicon Shapes Number Bonds of 10 Missing Numbers

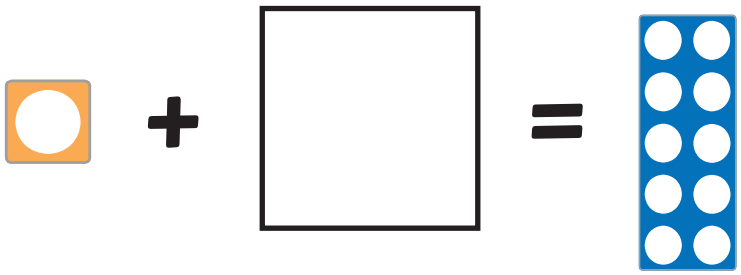

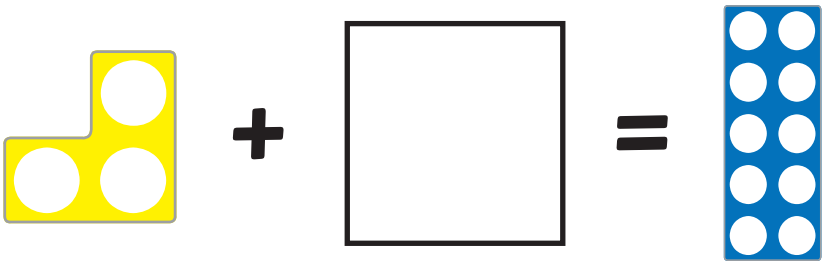

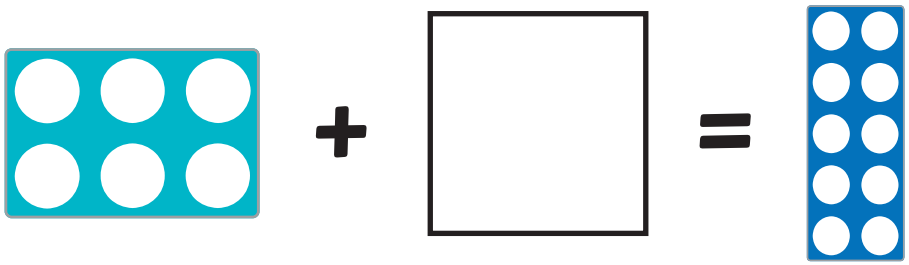

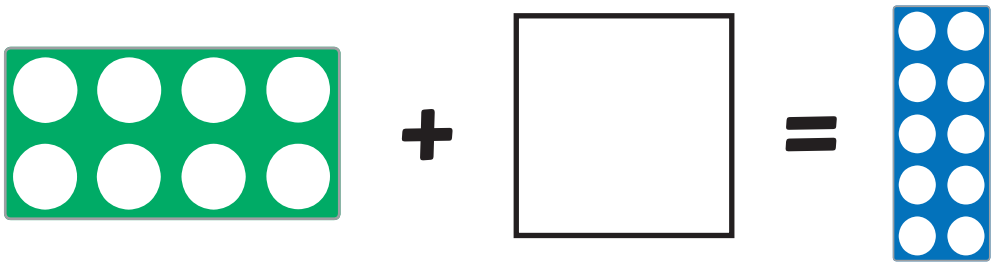

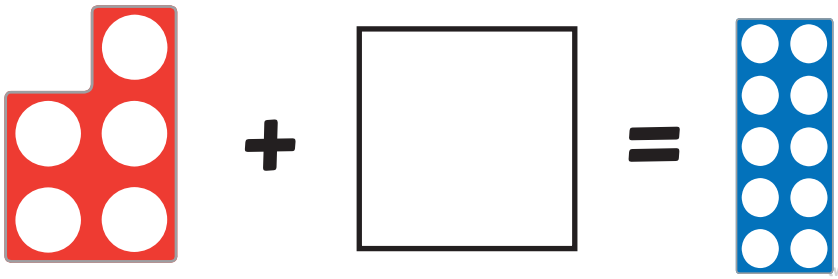

Use the Numicon Shapes to work out the missing number in each question.

twinkl.com

visit twinkl.com
visit oxfordprimary.co.uk/numicon-apparatus
Numicon is a registered trade mark © Oxford University Press.

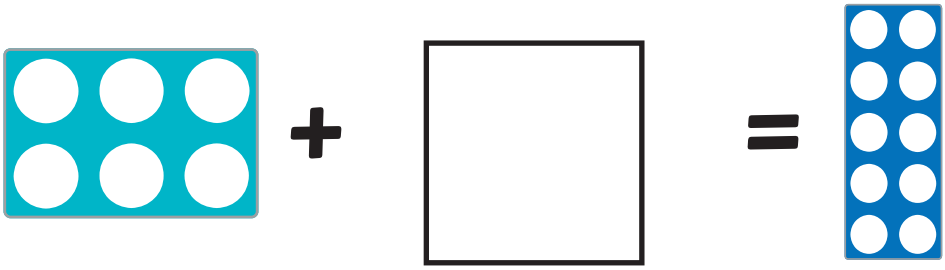

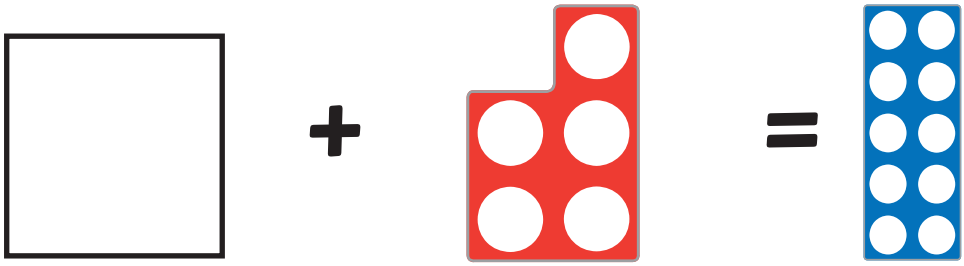

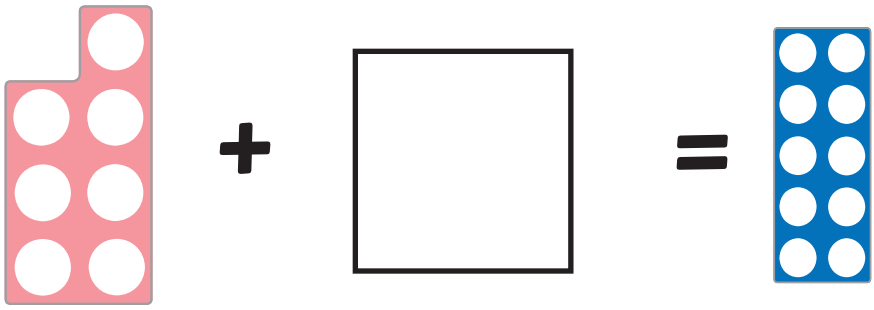

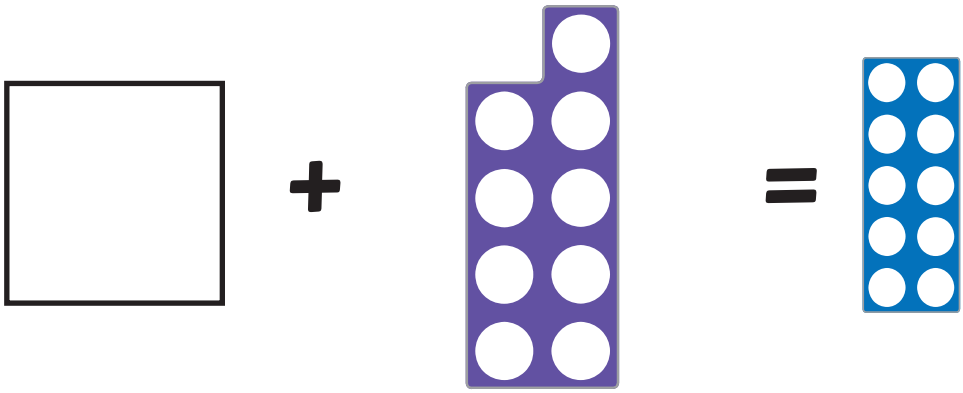

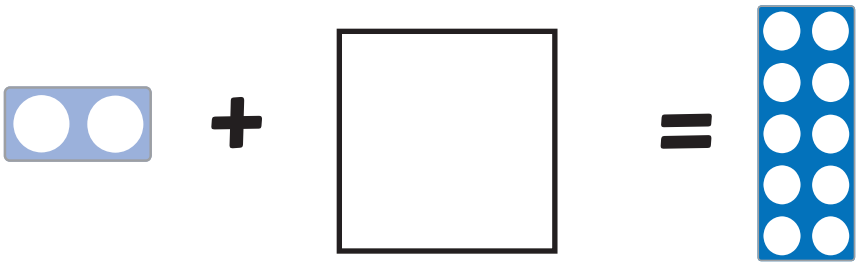

visit twinkl.com
visit oxfordprimary.co.uk/numicon-apparatus
Numicon is a registered trade mark © Oxford University Press.

Superhero Missing Numbers

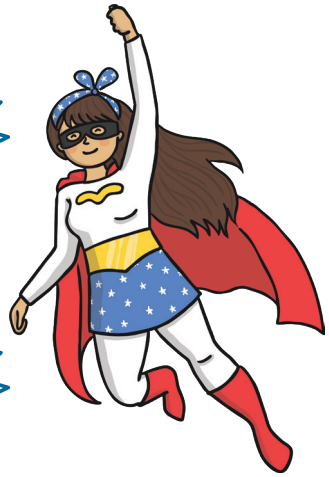

Can you find the missing numbers?

5 + ☐ = 10

10 = 2 + ☐

☐ + 3 = 10

10 = ☐ + 8

7 + ☐ = 10

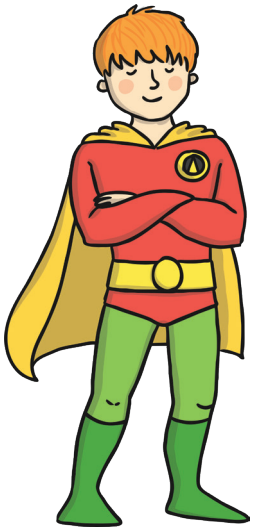

☐ + 4 = 10

10 + ☐ = 10

visit twinkl.com

visit oxfordprimary.co.uk/numicon-apparatus

Numicon is a registered trade mark © Oxford University Press.